Naming Fractions

Name each fraction.

two thirds	$\frac{2}{3}$
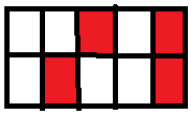	_____
four fifths	_____
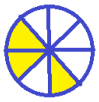	_____
one eighth	_____
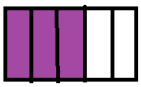	_____
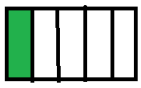	_____

one third	_____
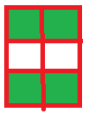	_____
three fourths	_____
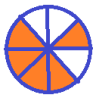	_____
five sixths	_____
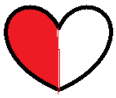	_____
three fifths	_____